19.6.20

Add the coins together to find out how much money is in each purse.

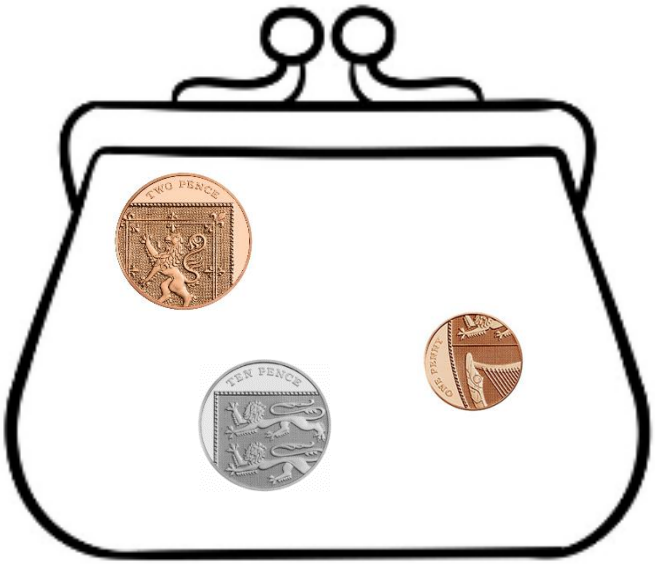

_____

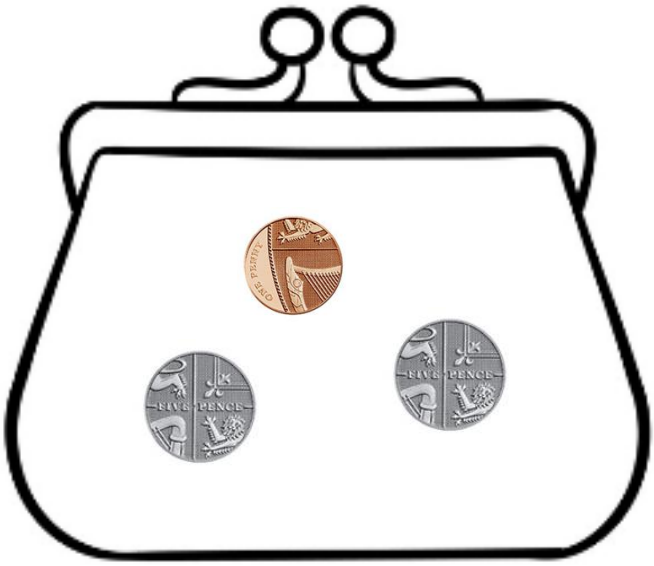

_____

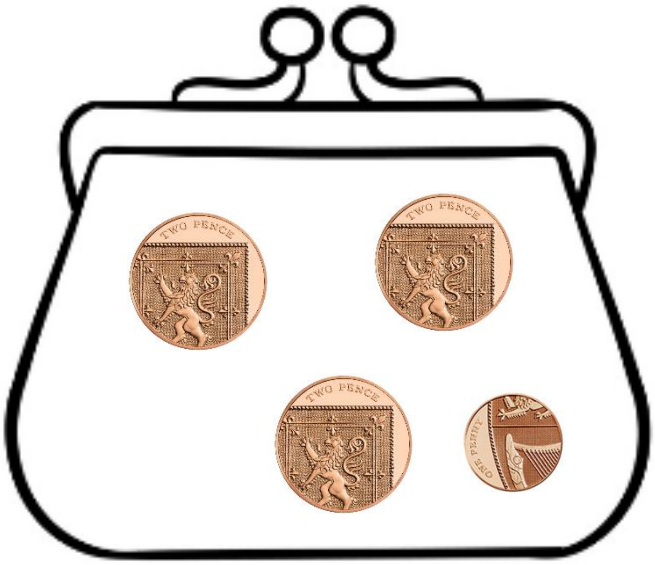

_____

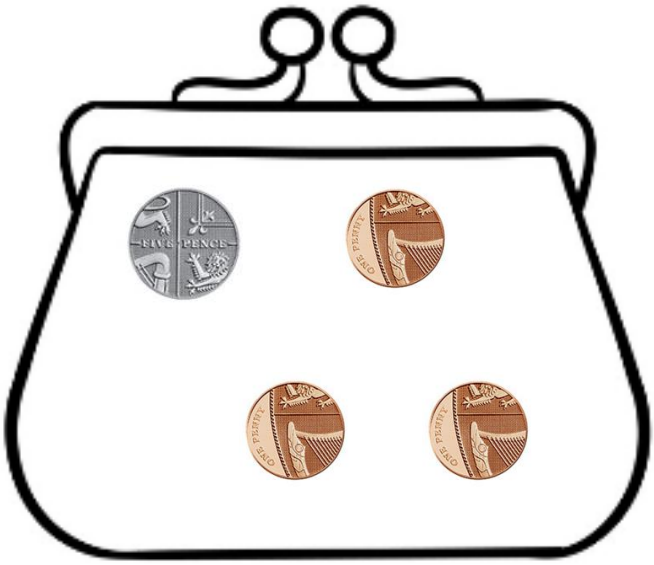

_____

19.6.20

<u>Add the coins together to find out how much money is in each purse.</u>

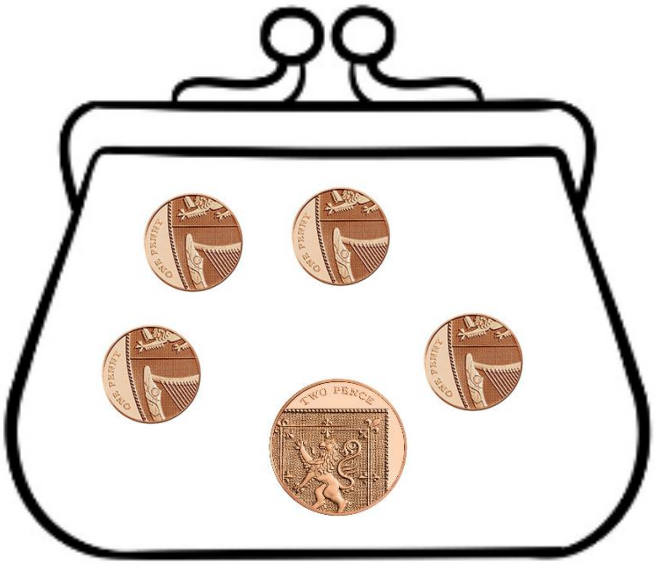

_____

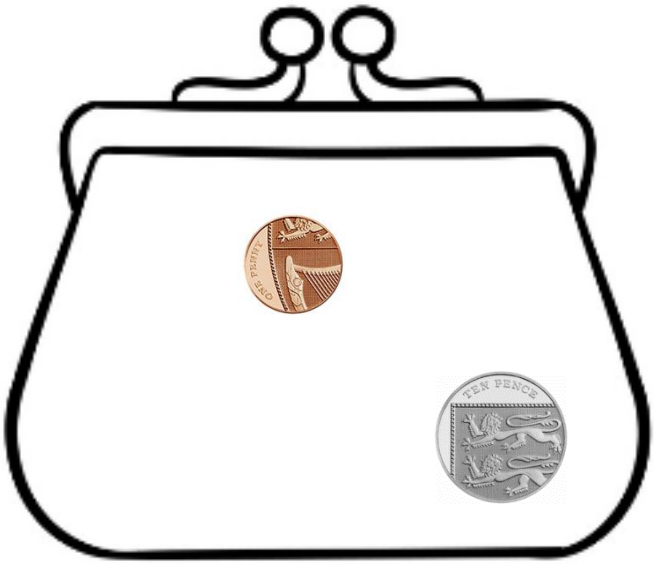

_____

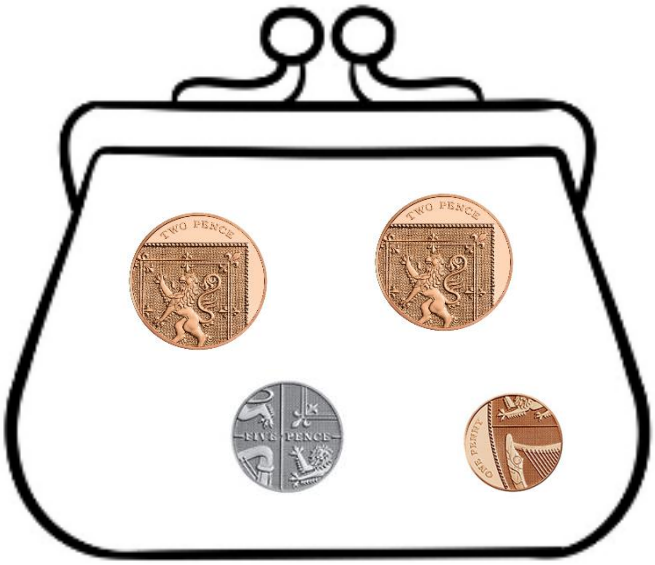

_____

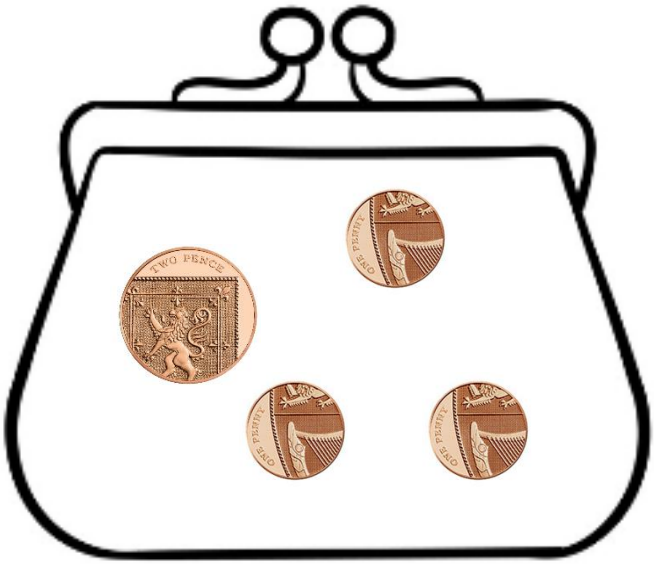

_____